KindergartenWorksheets.net

www.kindergartenworksheets.net

Subtract and Match Worksheet with Chicks

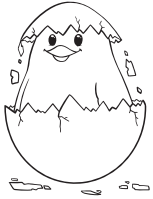

Name_____

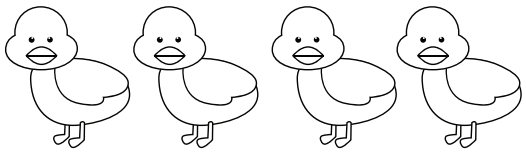

Draw a line to match the questions on the left with the correct number of images on the right.

4 - 1 =

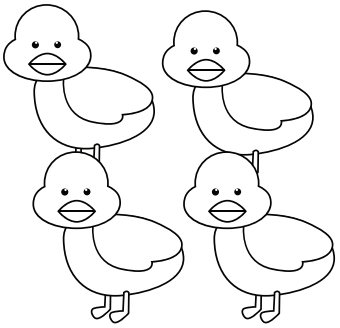

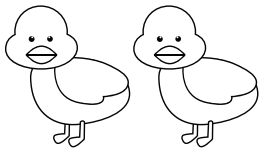

2 - 1 =

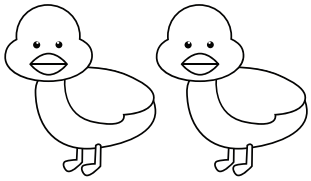

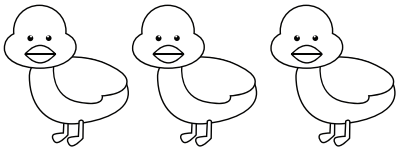

3 - 1 =

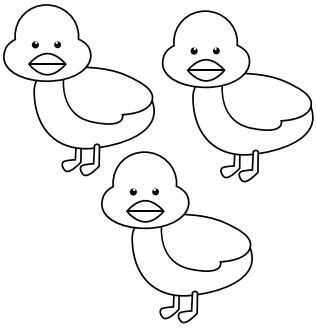

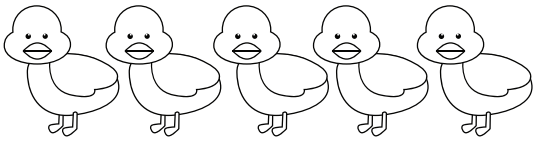

5 - 1 =

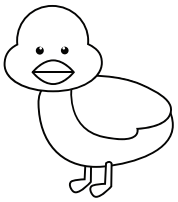

Copyright © 2017-2023 KindergartenWorksheets.net
All Rights Reserved