KindergartenWorksheets.net
www.kindergartenworksheets.net

Column Subtraction with Birds Worksheet

Name_____

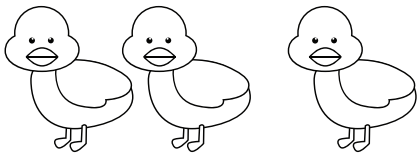

3
- 2
_____

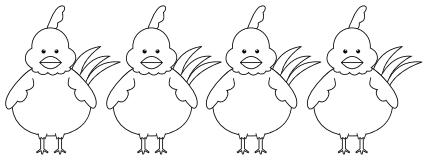

4
- 3
_____

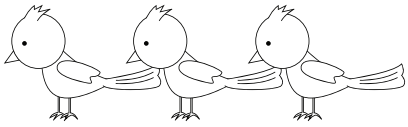

3
- 1
_____

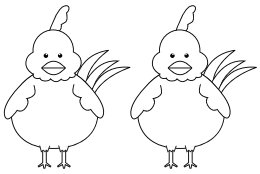

2
- 1
_____

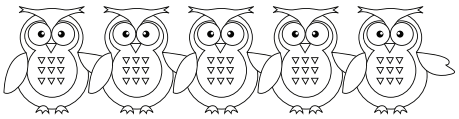

5
- 2
_____

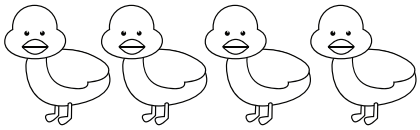

4
- 2
_____

Copyright © 2017-2023 KindergartenWorksheets.net
All Rights Reserved