KindergartenWorksheets.net

www.kindergartenworksheets.net

Basic Subtraction with Pictures Worksheet

Name_____

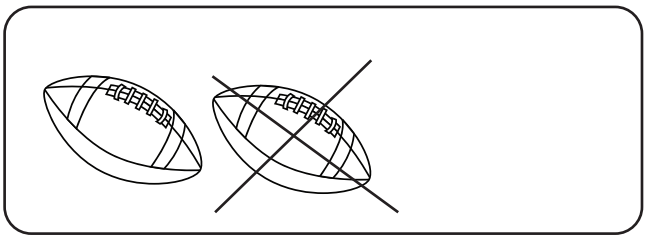

2 – 1 = ☐

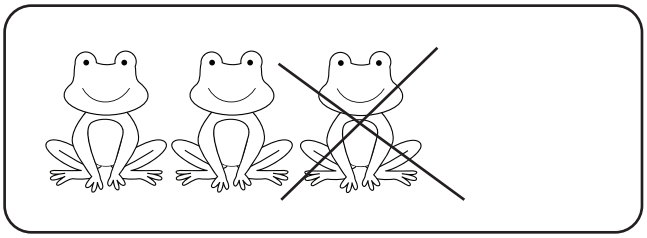

3 – 1 = ☐

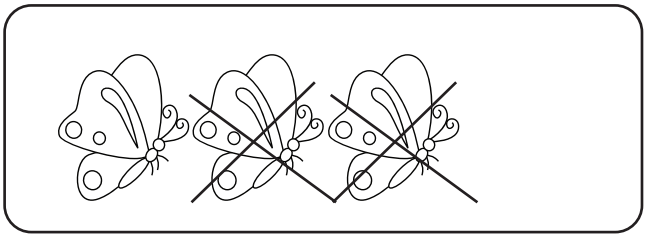

3 – 2 = ☐

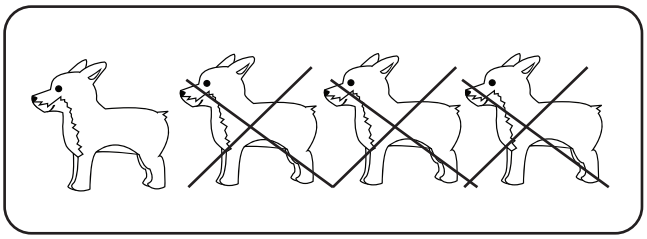

4 – 3 = ☐

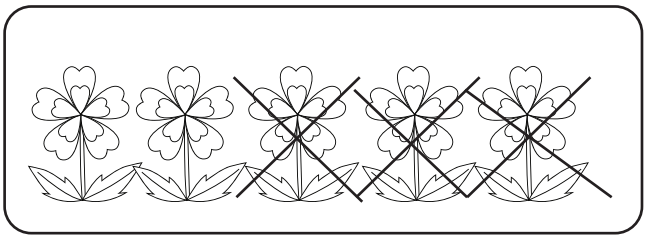

5 – 3 = ☐

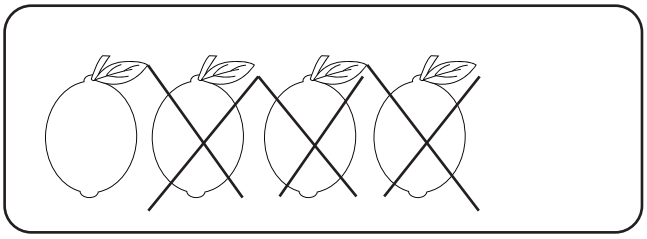

4 – 3 = ☐

Copyright © 2017-2023 KindergartenWorksheets.net
All Rights Reserved