KindergartenWorksheets.net
www.kindergartenworksheets.net

Snail Number Match Worksheet

Name_____

How many pictures do you see in each box? Circle the correct number of pictures.

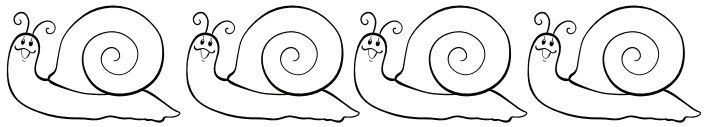	4 5 6
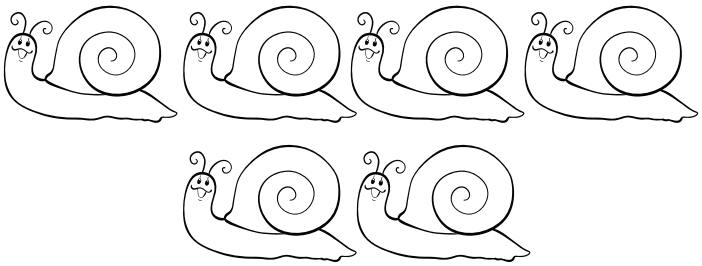	6 7 8
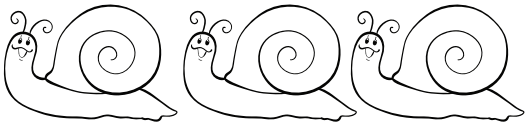	3 4 5
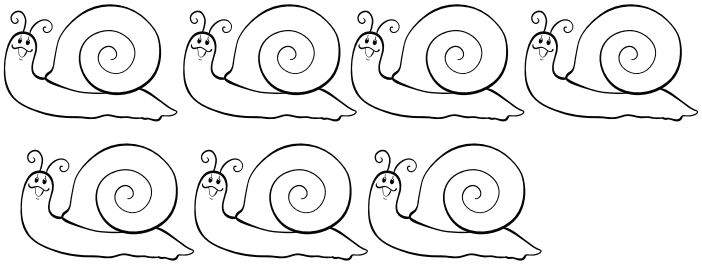	6 7 8
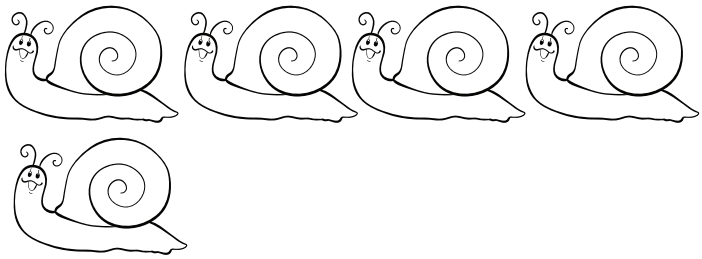	4 5 6

Copyright ©2023 KindergartenWorksheets.net
All Rights Reserved