KindergartenWorksheets.net
www.kindergartenworksheets.net

Comparing Numbers from 1 to 10 Worksheet

Name_____

Compare the two numbers in each row. Trace more or less to complete each sentence correctly.

10 is more / less than 9.

3 is more / less than 5.

1 is more / less than 4.

7 is more / less than 2.

8 is more / less than 6.

Copyright © 2017-2023 KindergartenWorksheets.net
All Rights Reserved