Length Measurement Worksheet

Name_____

How many blocks equal the length of these sea animals?
Write the answer in each box.

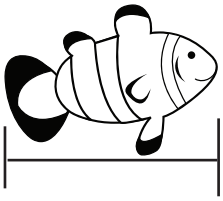

= ☐ blocks

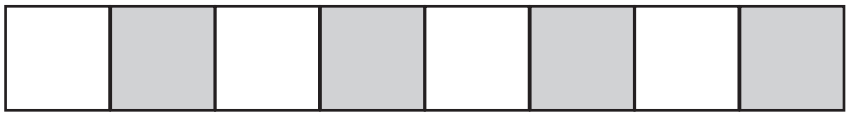

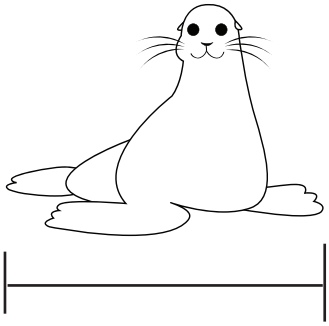

= ☐ blocks

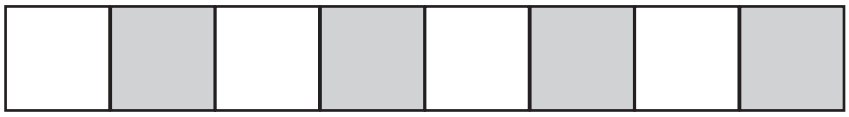

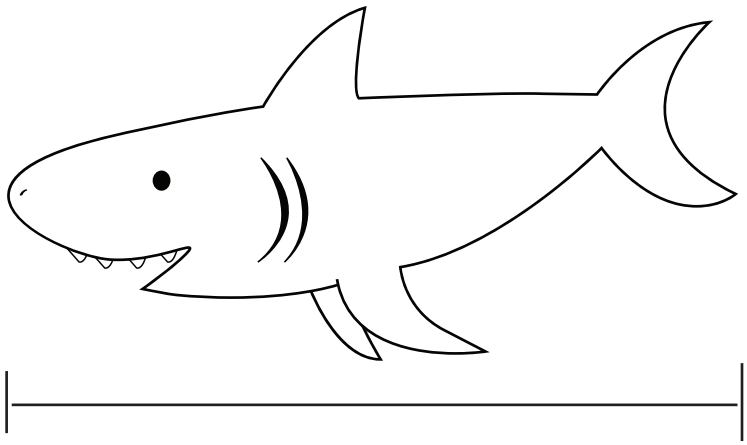

= ☐ blocks

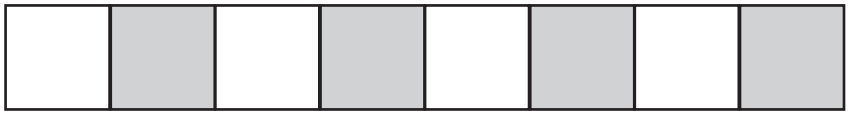