KindergartenWorksheets.net
www.kindergartenworksheets.net

Capacity Worksheet

Name _____

Write the number of the item that holds less for each row.

		Less		More
1	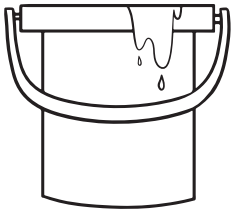 bucket		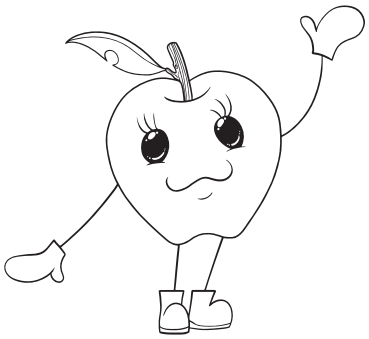	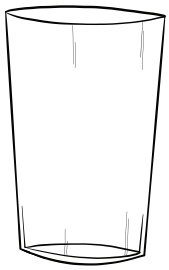
2	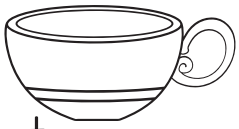 teacup			

		Less		More
1	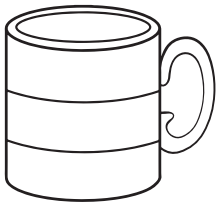 mug		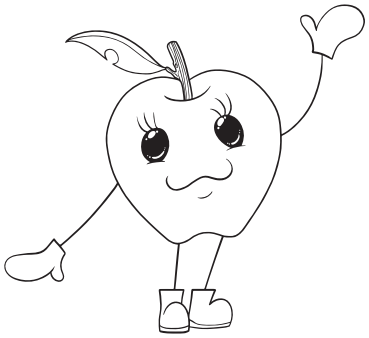	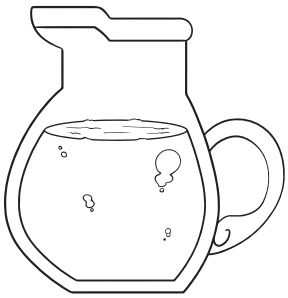
2	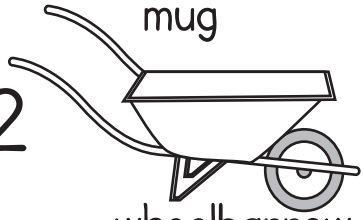 wheelbarrow			

		Less		More
1	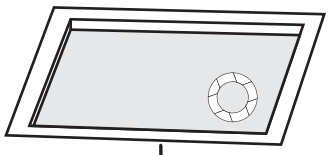 pool		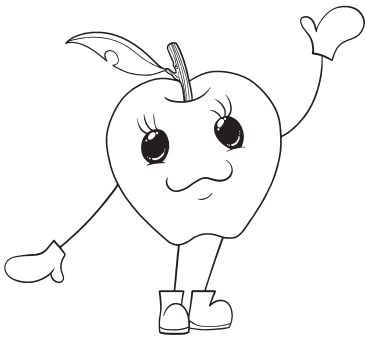	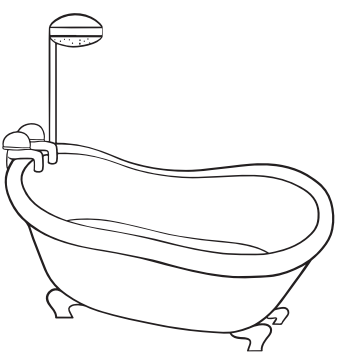
2	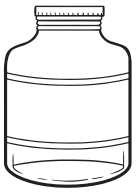 jar			

Copyright © 2020 KindergartenWorksheets.net
All Rights Reserved