Measuring Length Worksheet

Name_____

Cut out the ruler. Measure the length of the images and record the results.

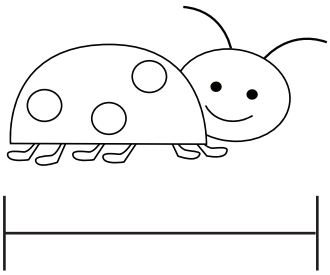

_____ blocks

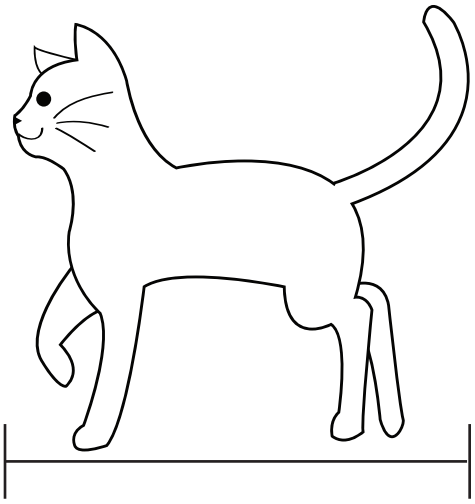

_____ blocks

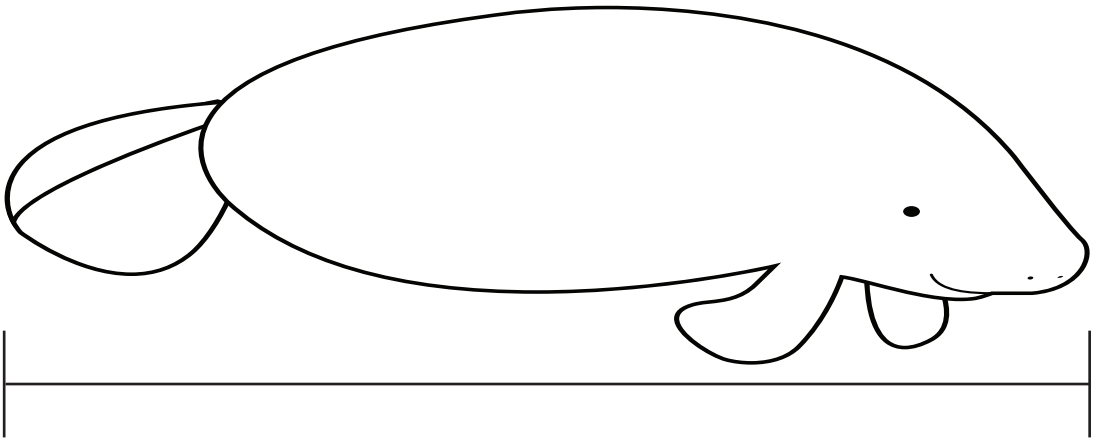

_____ blocks

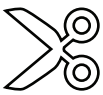

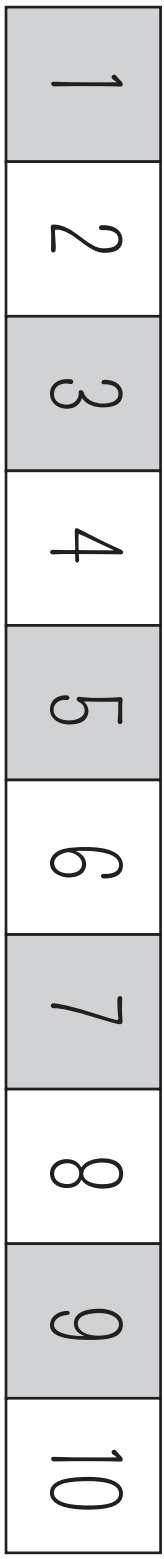