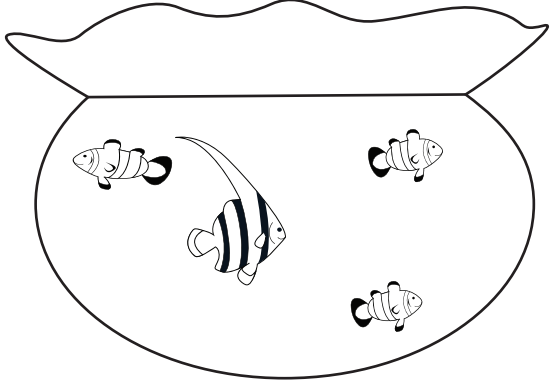


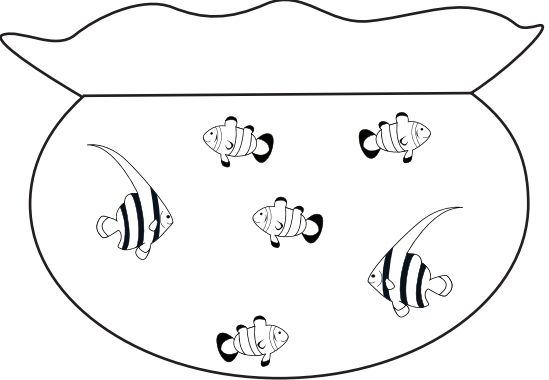


Name _____

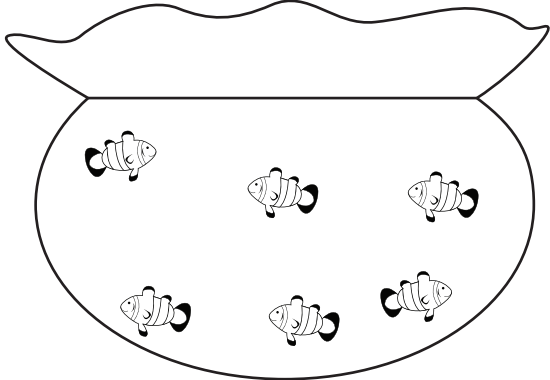
Count the number of fish in each fishbowl. Write the total number of fish and circle the bowl with the most fish in it.




Total number of fish =

A fishbowl containing five fish: one clownfish, one striped angelfish, and three smaller clownfish.

Total number of fish =

A fishbowl containing six fish: one clownfish, one striped angelfish, and four smaller clownfish.

Total number of fish =

A fishbowl containing six clownfish of various sizes.

Total number of fish =

A fishbowl containing eight fish: one clownfish, one striped angelfish, and six smaller clownfish.