Adding to 10 Worksheet

Name_____

Color the empty circles and write the numbers that make up 10 in each box.

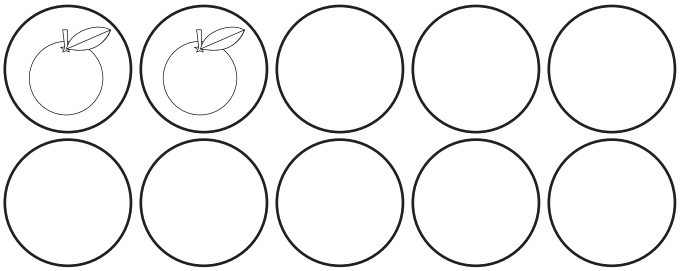

2 + _____ =10

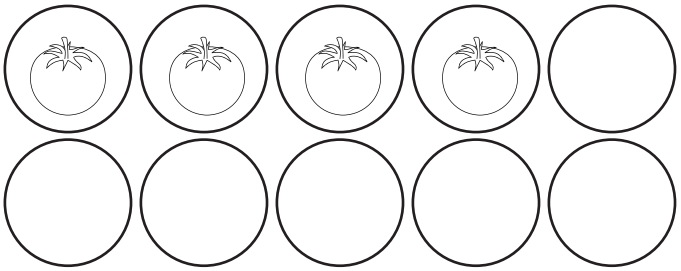

4 + _____ =10

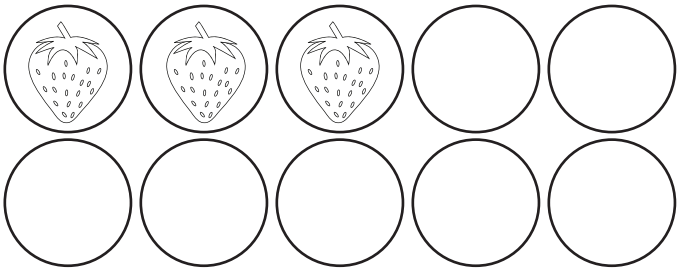

3 + _____ =10

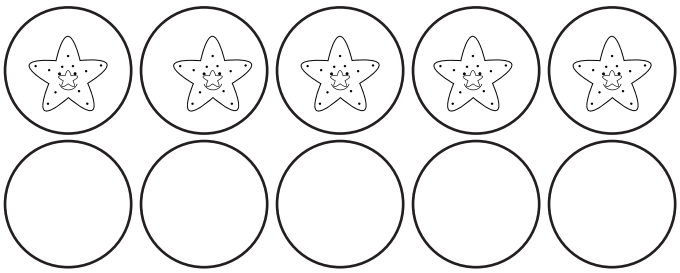

5 + _____ =10

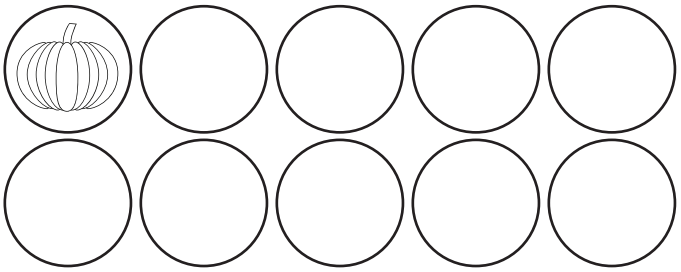

1 + _____ =10

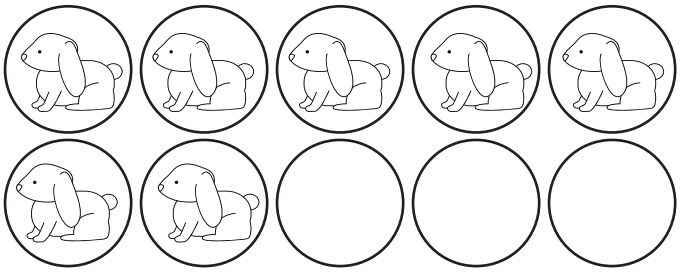

7 + _____ =10