KindergartenWorksheets.net
www.kindergartenworksheets.net

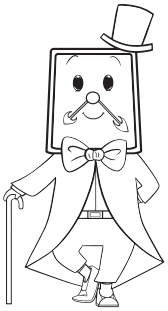

Mr. Top Hat's Telling Time Worksheet

Name_____

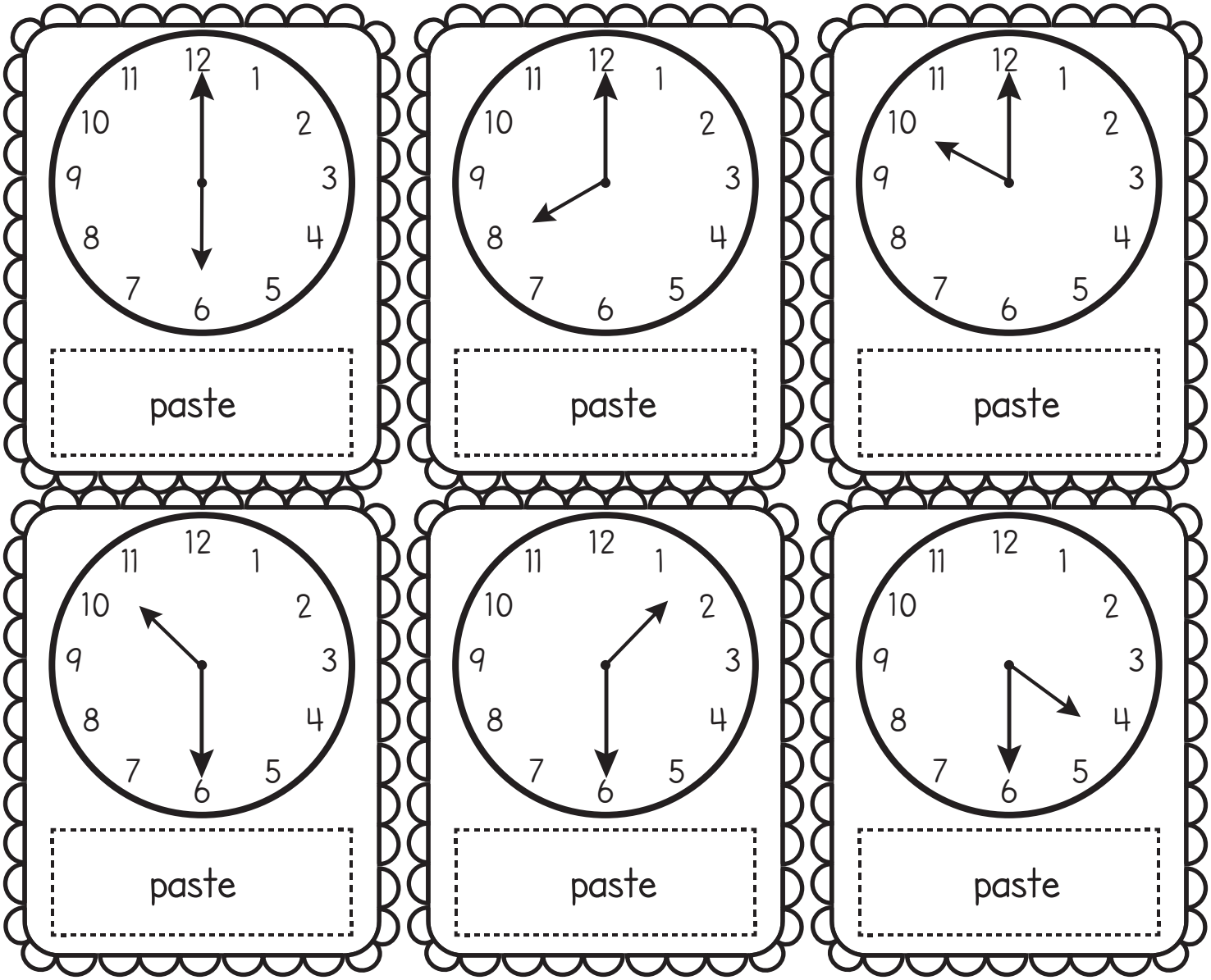

Mr. Top Hat wants to know what time each clock is showing. Let's help him by cutting and pasting the correct time for each clock.

Copyright © 2020 KindergartenWorksheets.net
All Rights Reserved

1 : 30	10 : 00	4 : 30
6 : 00	8 : 00	10 : 30