KindergartenWorksheets.net
www.kindergartenworksheets.net

Valentine's Day Math Worksheet

Making 10

Name_____

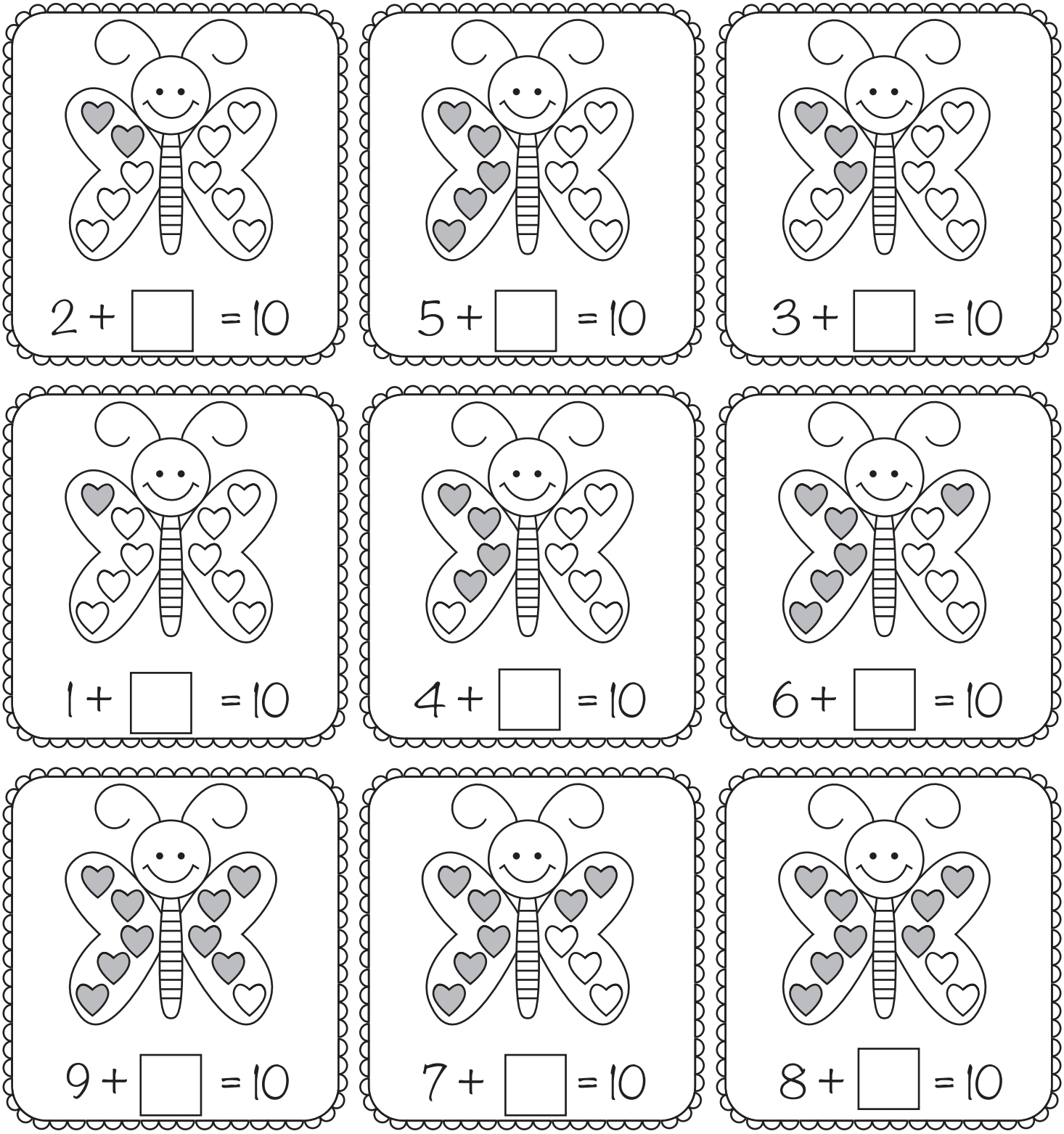

Count the number of hearts that are colored. Color the empty hearts and write the numbers that make up 10 in each box