Easy Addition Worksheet

Name_____

Add the number of images in each box and write the answer in the last box.

1 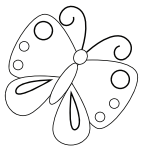	+	2 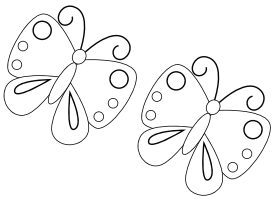	=	
2 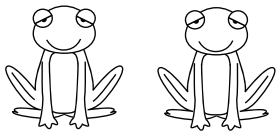	+	2 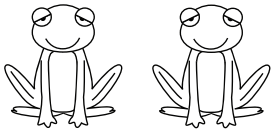	=	
4 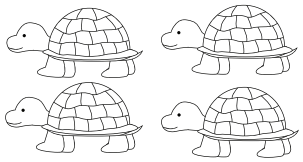	+	2 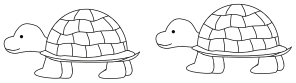	=	
3 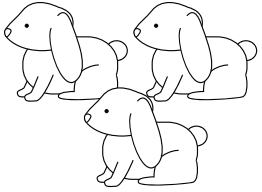	+	4 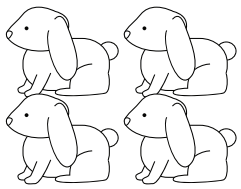	=	
4 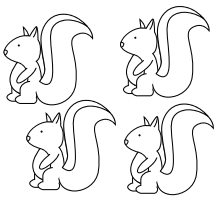	+	4 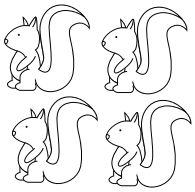	=	