Basic Addition Worksheet

Name_____

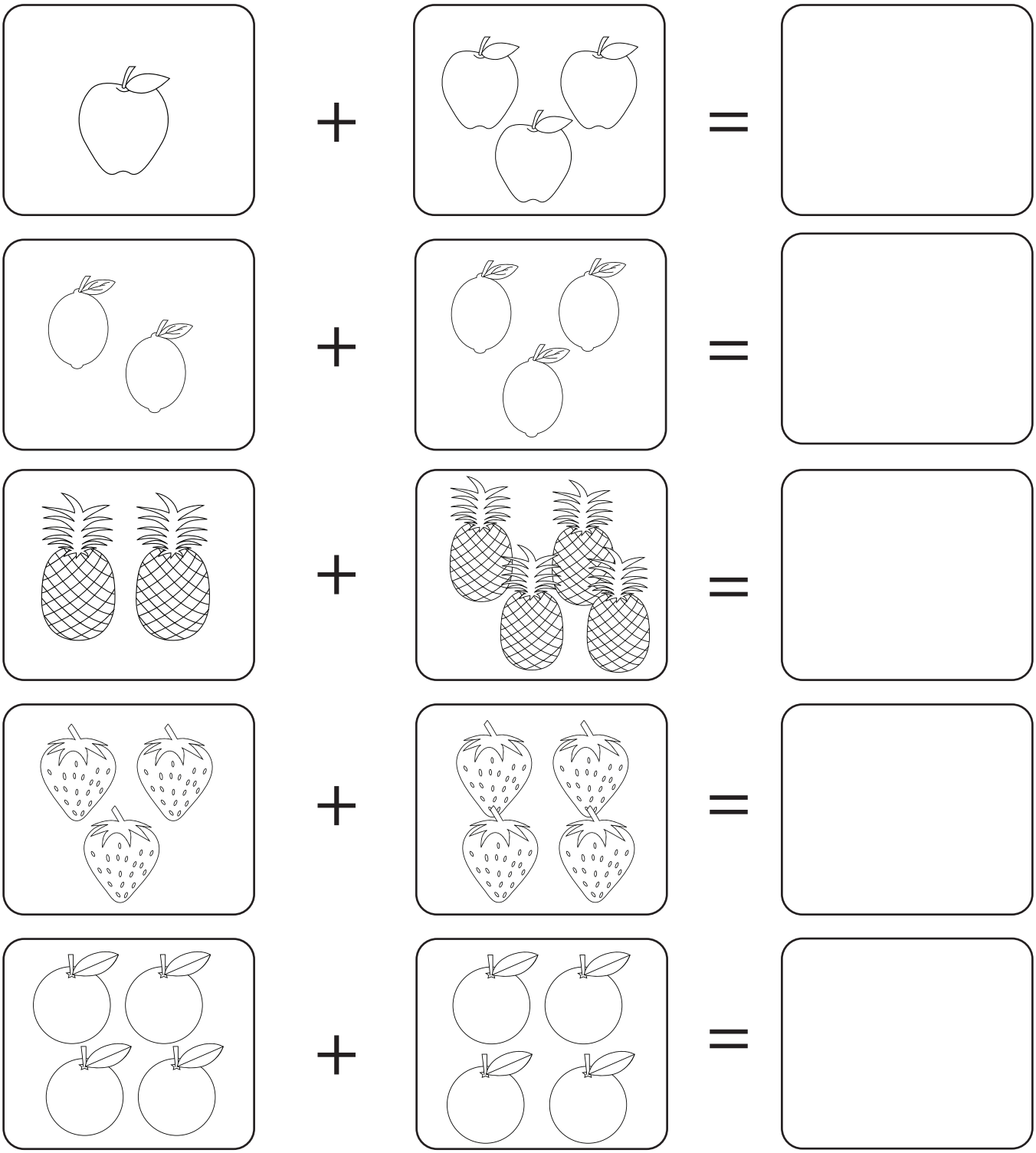

Add the number of images in each box and write the answer in the last box.