KindergartenWorksheets.net
www.kindergartenworksheets.net

Animal Measurement Worksheet

Name_____

How many blocks equal the length or height of these animals?
Write the answer in each box.

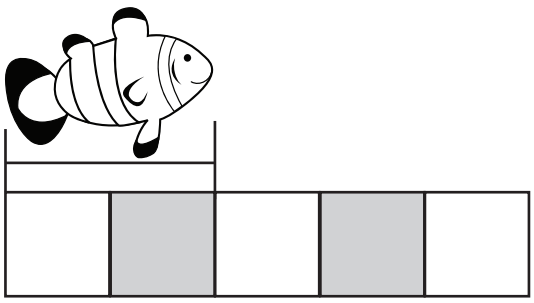

blocks

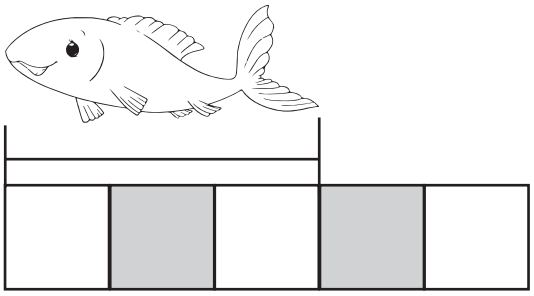

blocks

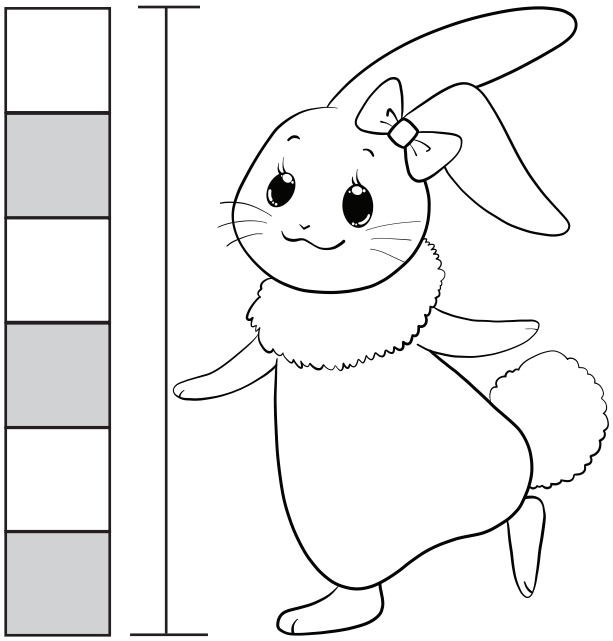

blocks

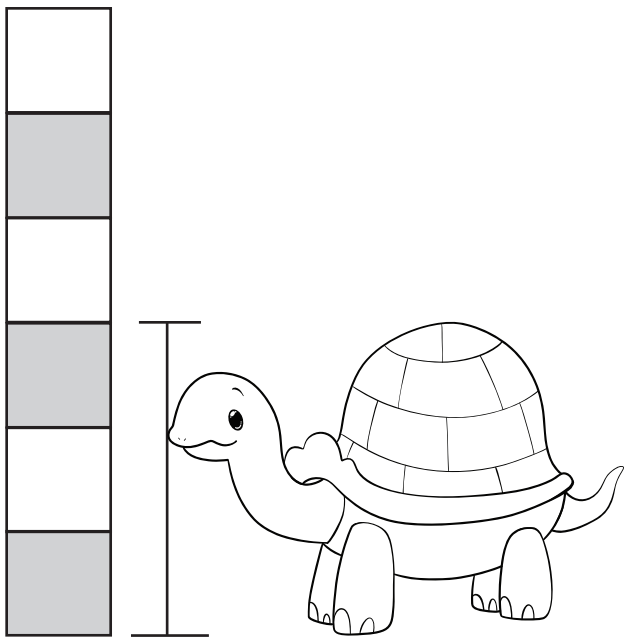

blocks

Copyright ©2023 KindergartenWorksheets.net
All Rights Reserved