www.kindergartenworksheets.net

Measuring Length Worksheet

Name_____

Cut out the ruler. Measure the length of the images and record the results.

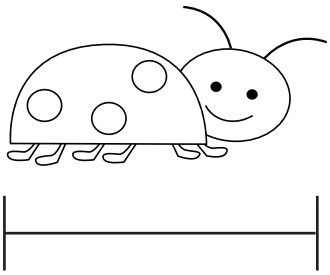

☐ blocks

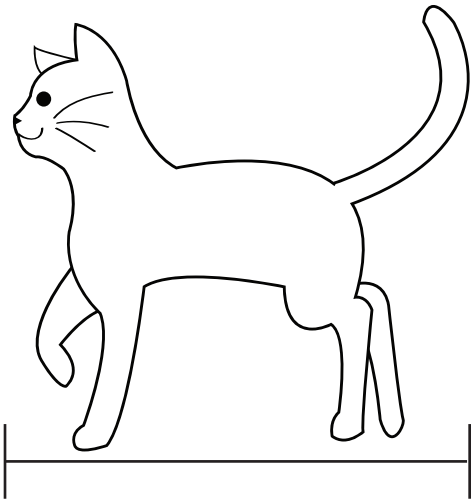

☐ blocks

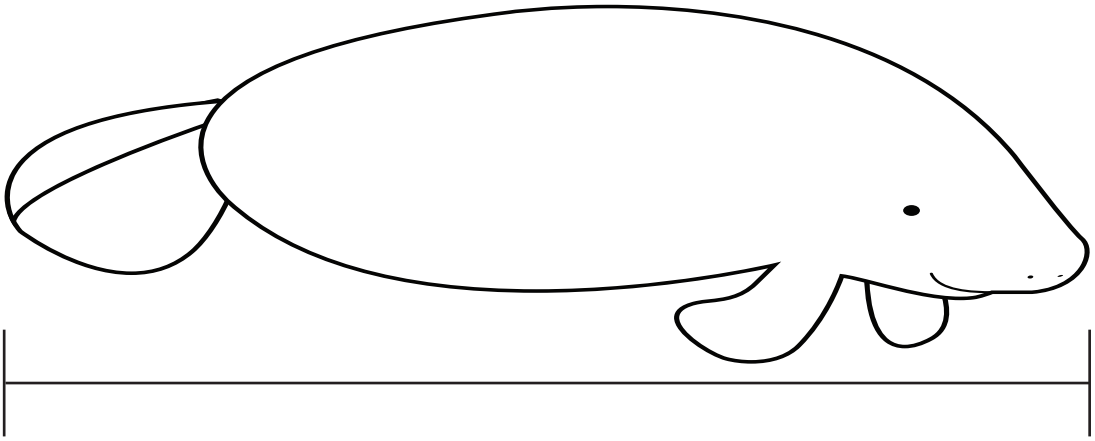

☐ blocks

1 2 3 4 5 6 7 8 9 10

Copyright © 2017-2023 KindergartenWorksheets.net
All Rights Reserved