www.kindergartenworksheets.net

Counting Cats Worksheet

Name_____

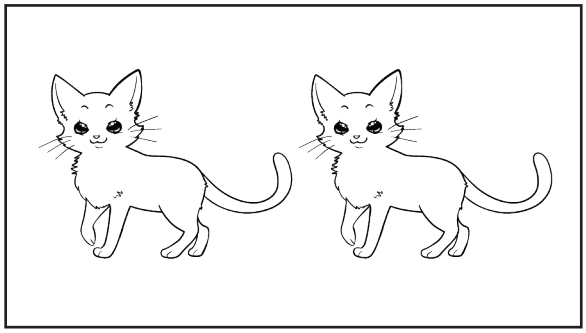

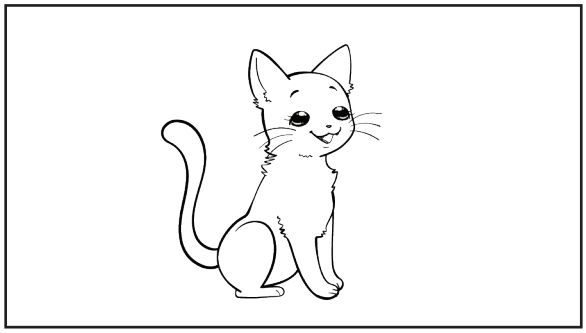

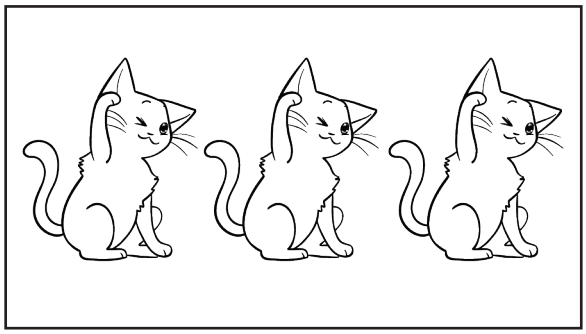

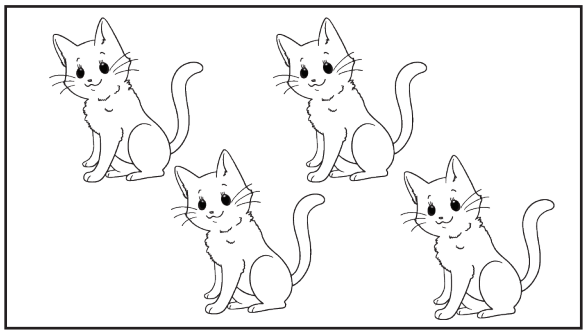

Trace the numbers. Count the number of cats in each box. Draw a line to match the total number of cats with the number on the right.

4

2

1

3

Copyright © 2017-2023 KindergartenWorksheets.net
All Rights Reserved